Name: _____
Period: _____
Date: _____

Activity 21: Array of Stars

What part of the stars are black? What part are white?
Write your answer in words, as a fraction, as a decimal, and as a percent.

★★☆★☆★★☆★☆
★★☆★☆★★☆☆☆

		In words	As a fraction	As a decimal	As a percent
What part of the stars are	Black	___ out of ___			
	White	___ out of ___			

☆☆☆★☆★☆☆☆☆
☆★☆★☆★☆☆☆☆

		In words	As a fraction	As a decimal	As a percent
What part of the stars are	Black	___ out of ___			
	White	___ out of ___			

Activity 21: Array of Stars

Notes

Answer Key

★★☆★☆★★☆★☆
★★☆★☆★★☆☆☆

		In words	As a fraction	As a decimal	As a percent
What part of the stars are	Black	Eleven out of twenty	$\frac{11}{20}$	0.55	55%
	White	Nine out of twenty	$\frac{9}{20}$	0.45	45%

☆☆☆★☆★☆☆☆☆
☆★☆★☆★☆☆☆☆

		In words	As a fraction	As a decimal	As a percent
What part of the stars are	Black	Five out of twenty	$\frac{5}{20}$	0.25	25%
	White	Fifteen out of twenty	$\frac{15}{20}$	0.75	75%